Name: _____

Show how to visualize and solve each problem in different ways.

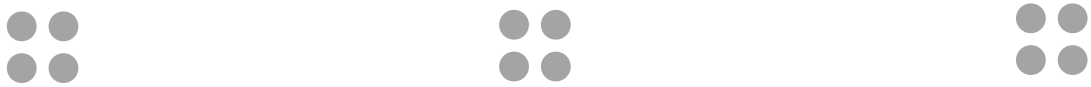

2 x 2 =

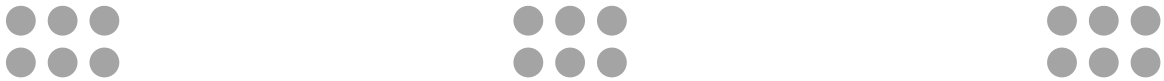

2 x 3 =

---

2 x 4 =

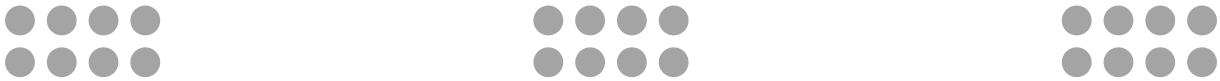

2 x 5 =

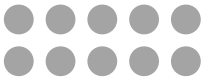

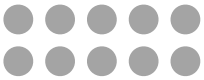

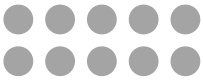

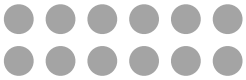

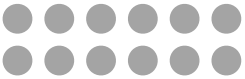

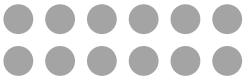

2 x 6 =

---

2 x 7 =

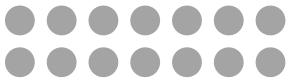

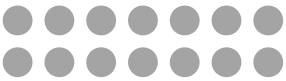

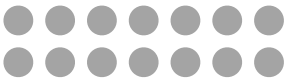

2 x 8 =

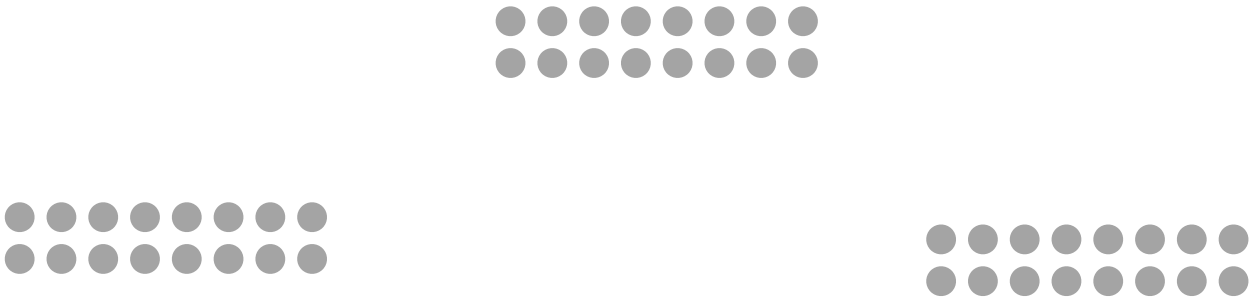

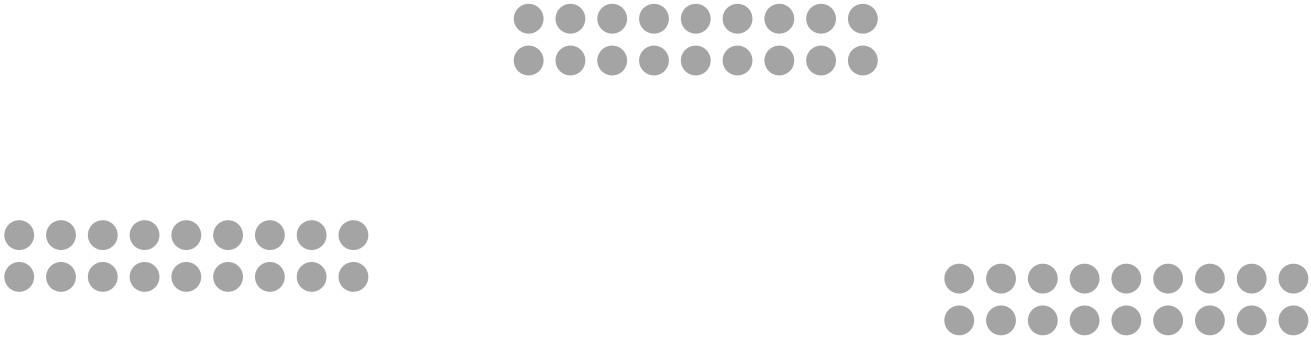

2 x 9 =

---

2 x 10 =

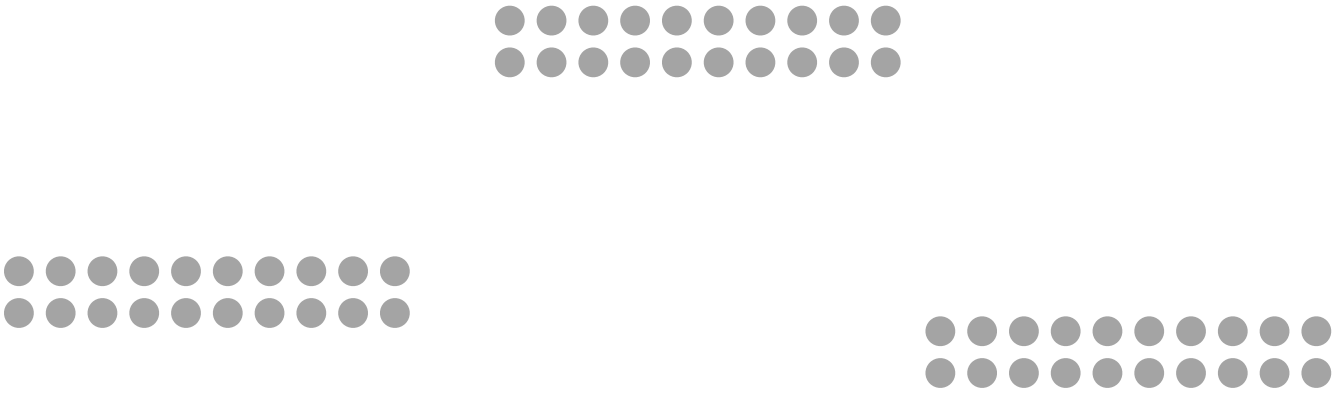

2 x 11 =

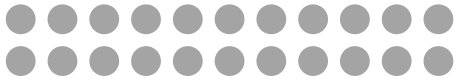

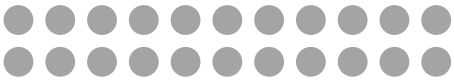

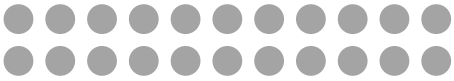

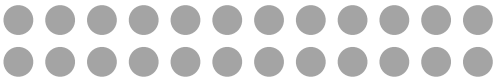

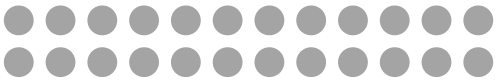

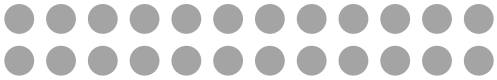

2 x 12 =

Name: _____

Show how to visualize and solve each problem in different ways.

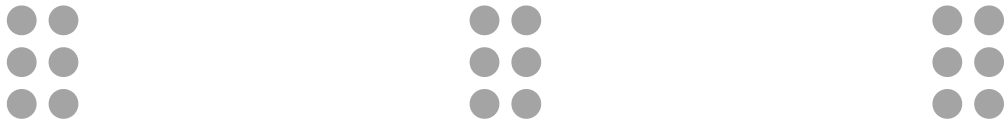

3 x 2 =

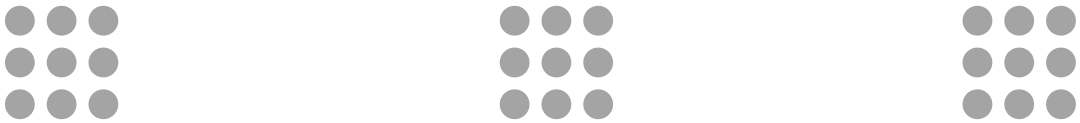

3 x 3 =

---

3 x 4 =

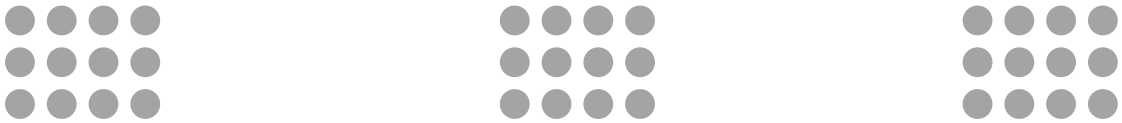

3 x 5 =

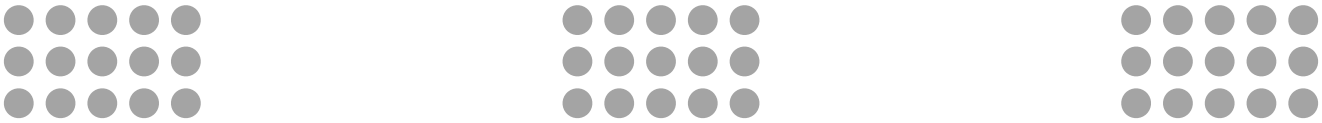

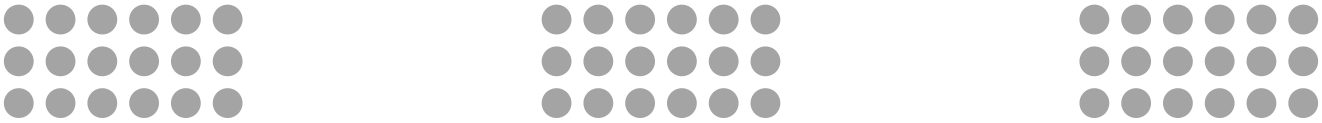

3 x 6 =

---

3 x 7 =

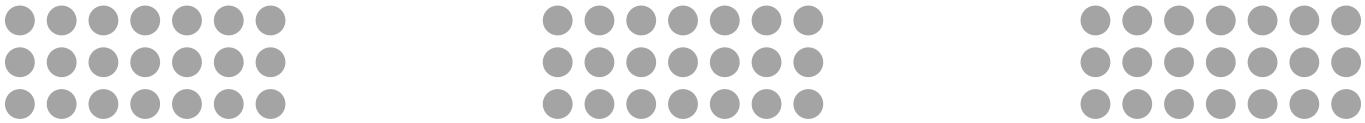

3 x 8 =

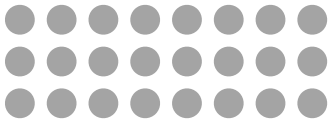

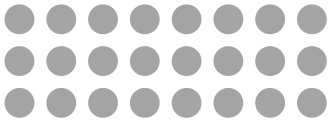

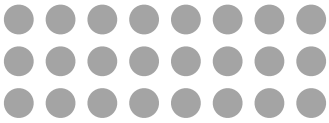

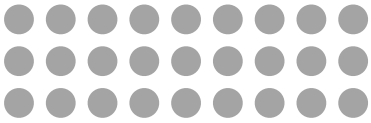

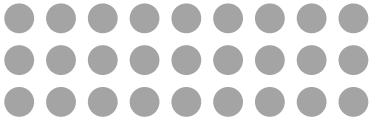

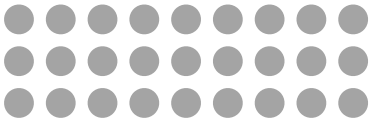

3 x 9 =

---

3 x 10 =

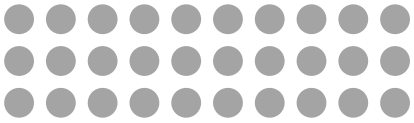

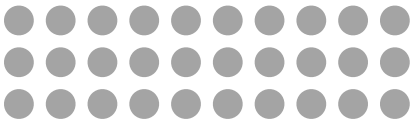

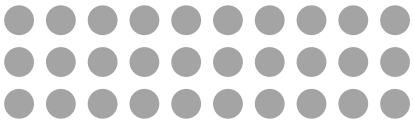

3 x 11 =

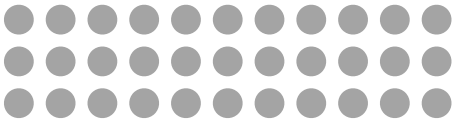

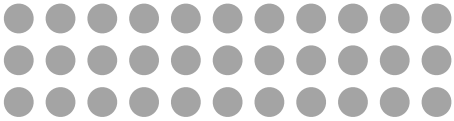

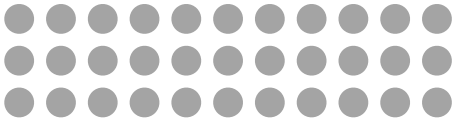

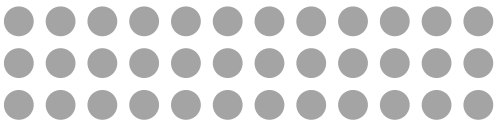

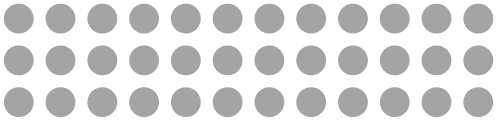

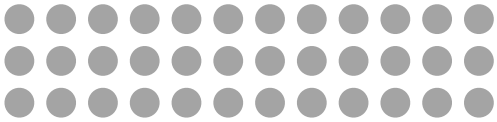

3 x 12 =

Name: _____

Show how to visualize and solve each problem in different ways.

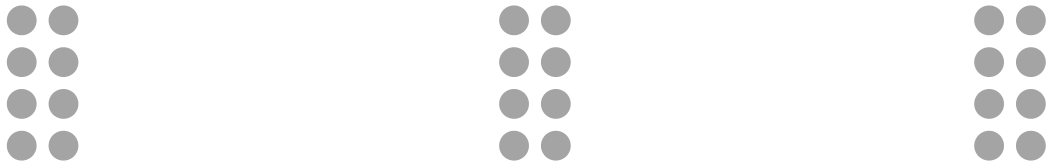

4 x 2 =

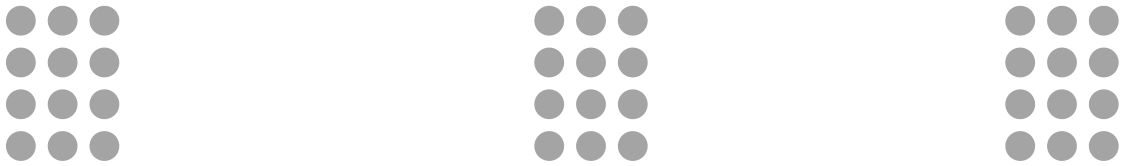

4 x 3 =

---

4 x 4 =

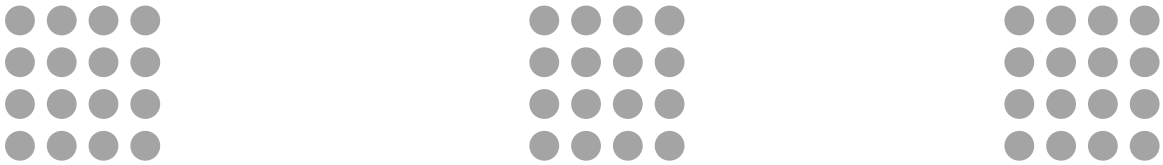

4 x 5 =

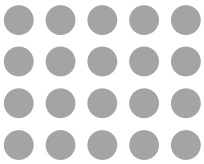

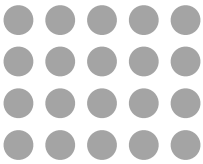

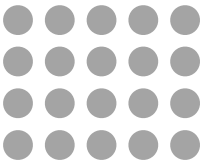

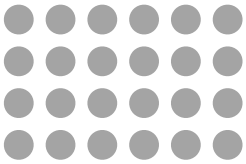

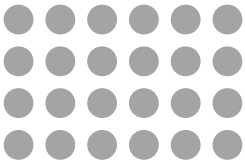

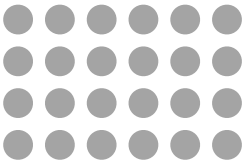

4 x 6 =

---

4 x 7 =

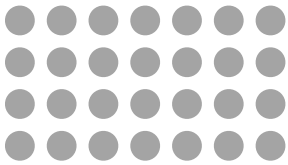

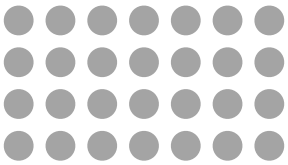

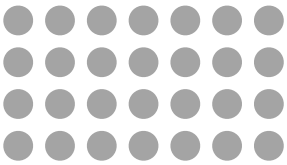

4 x 8 =

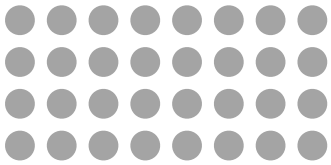

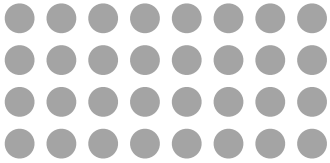

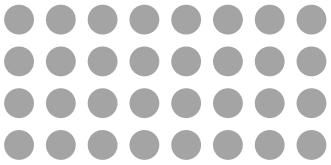

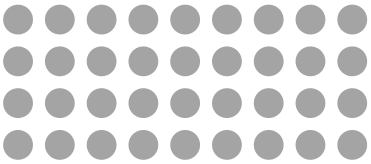

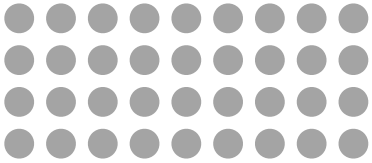

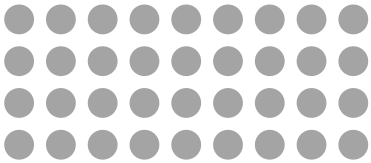

4 x 9 =

---

4 x 10 =

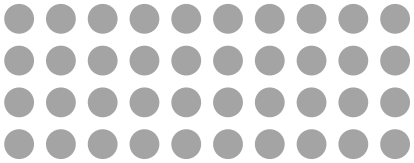

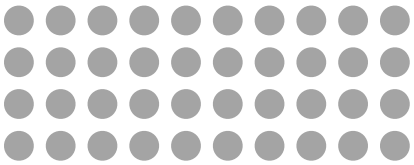

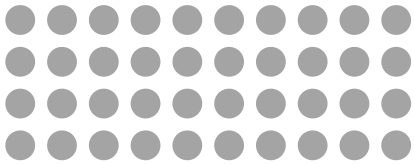

4 x 11 =

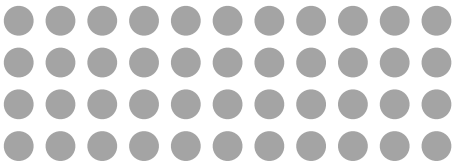

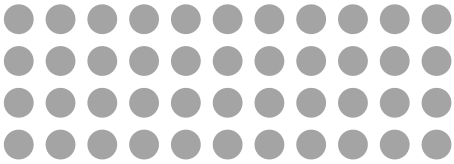

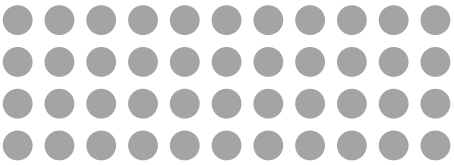

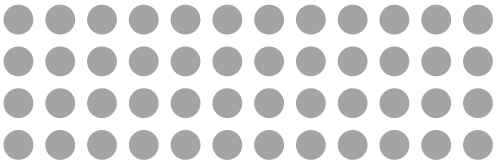

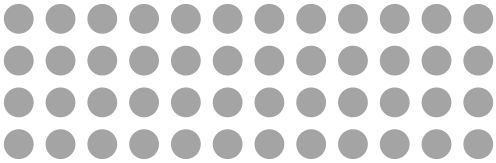

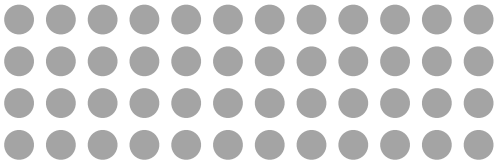

4 x 12 =

Name: _____

Show how to visualize and solve each problem in different ways.

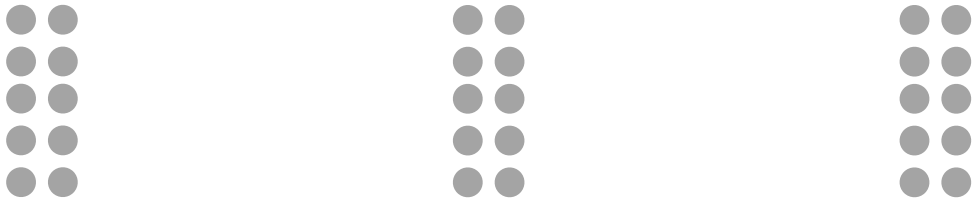

5 x 2 =

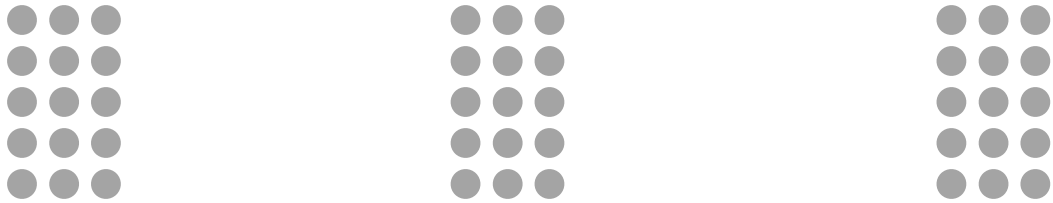

5 x 3 =

---

5 x 4 =

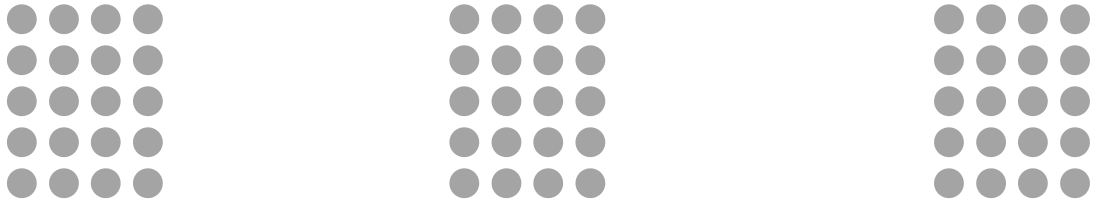

5 x 5 =

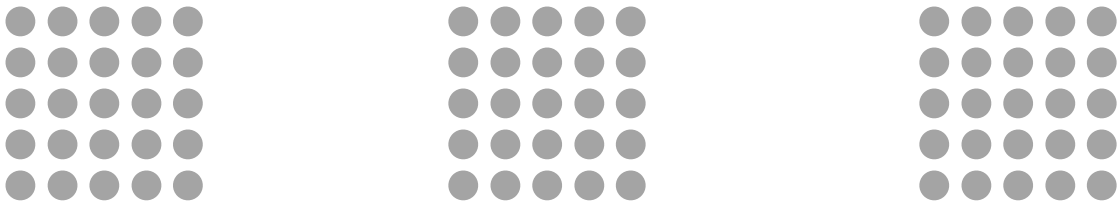

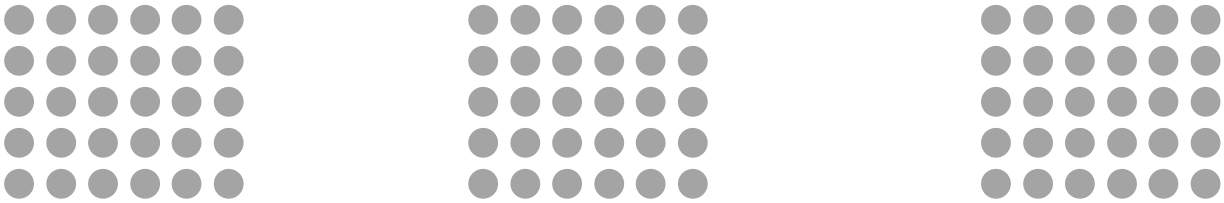

5 x 6 =

---

5 x 7 =

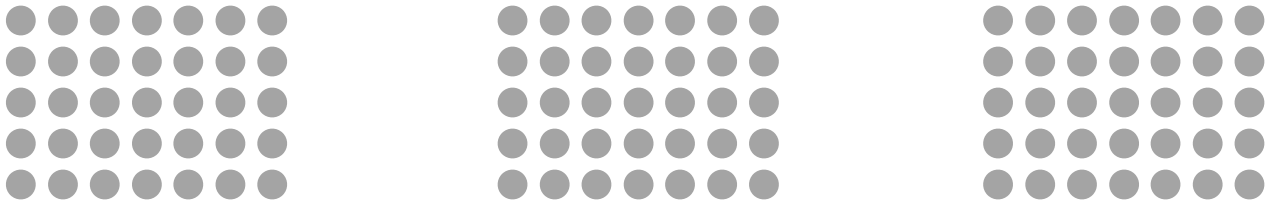

5 x 8 =

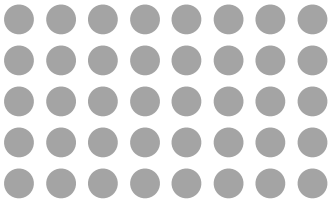

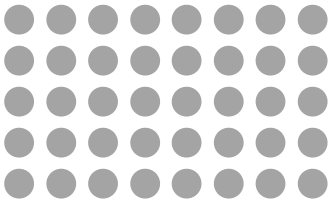

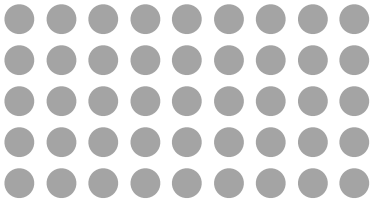

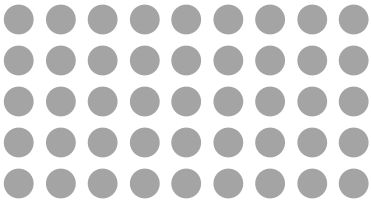

5 x 9 =

---

5 x 10 =

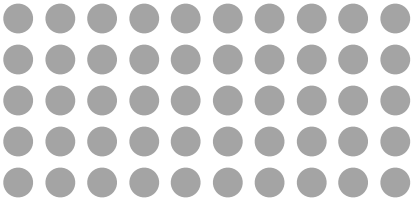

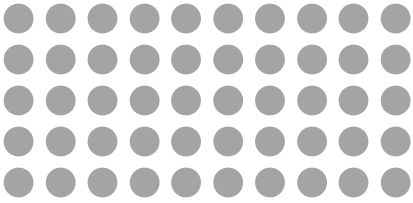

5 x 11 =

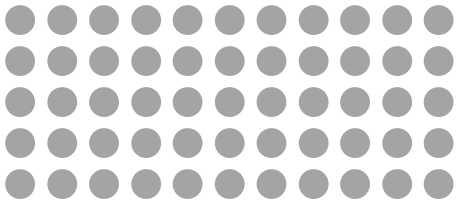

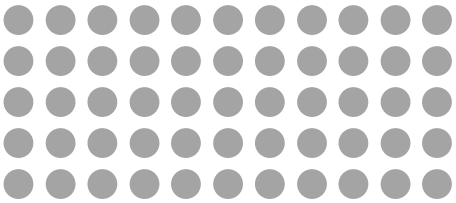

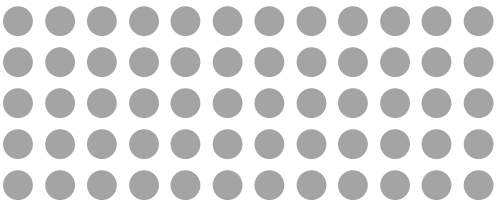

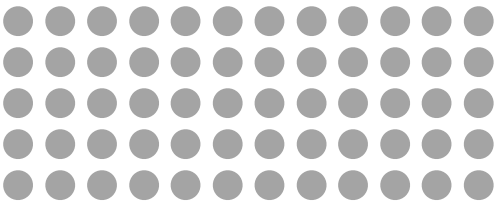

5 x 12 =

Name: _____

Show how to visualize and solve each problem in different ways.

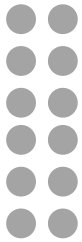

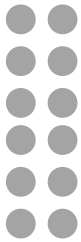

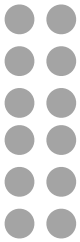

6 x 2 =

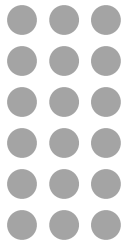

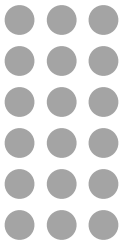

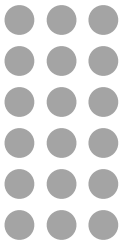

6 x 3 =

---

6 x 4 =

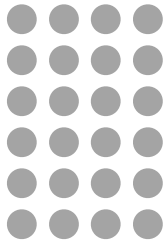

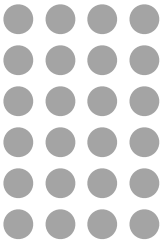

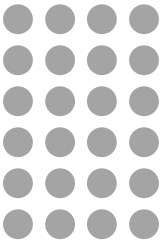

6 x 5 =

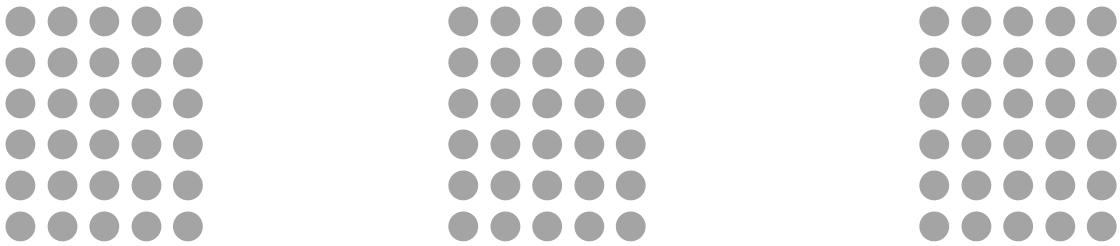

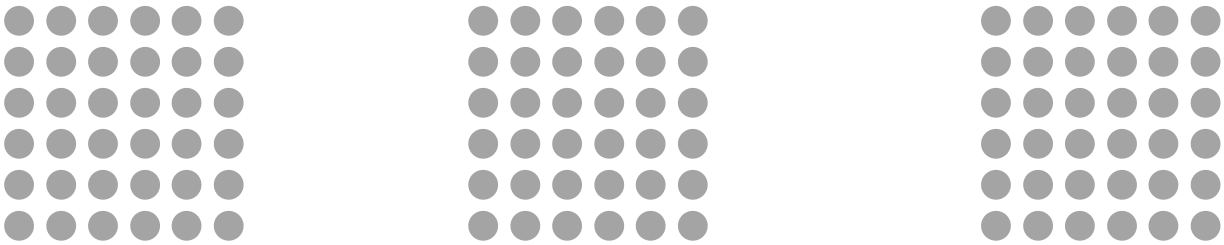

6 x 6 =

---

6 x 7 =

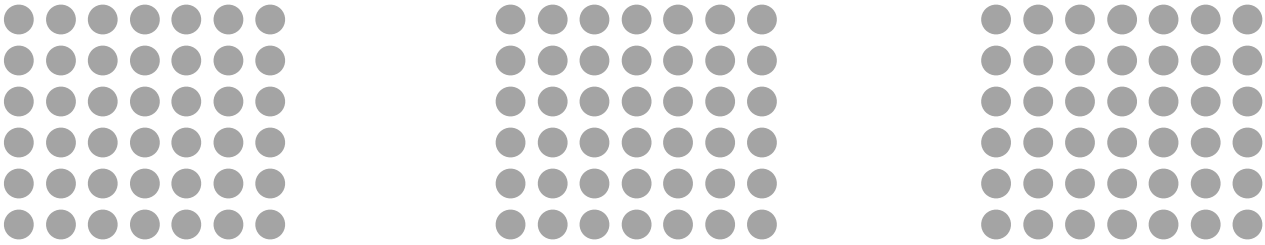

6 x 8 =

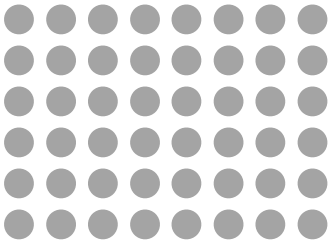

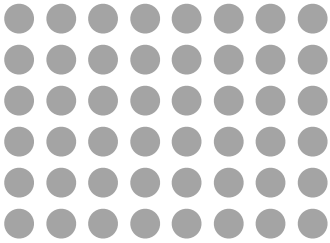

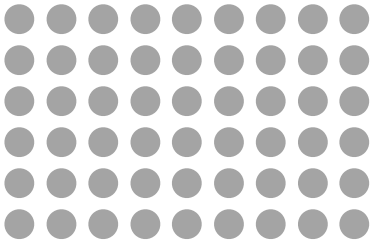

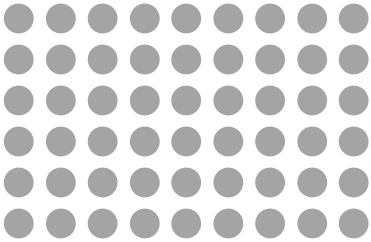

6 x 9 =

---

6 x 10 =

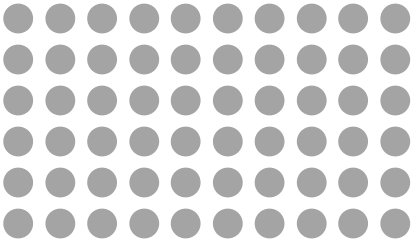

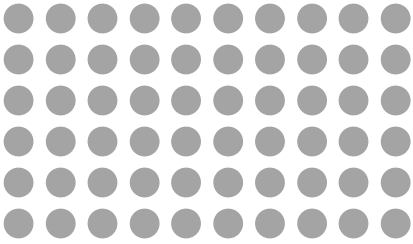

6 x 11 =

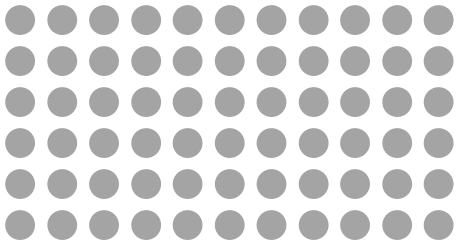

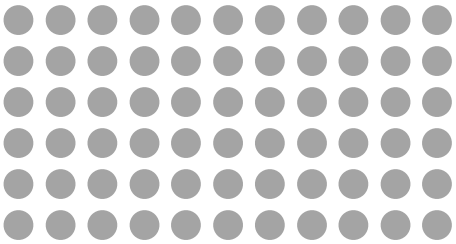

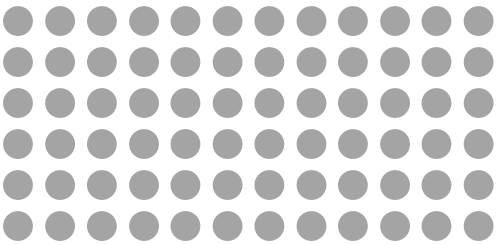

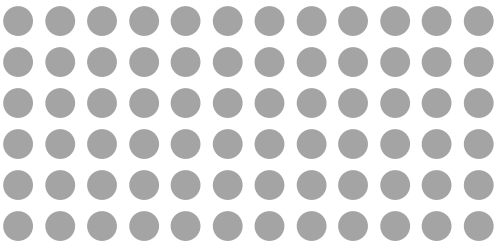

6 x 12 =

Name: _____

Show how to visualize and solve each problem in different ways.

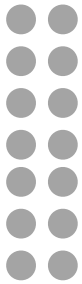

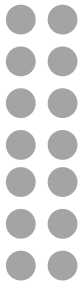

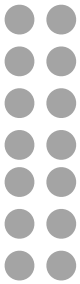

7 x 2 =

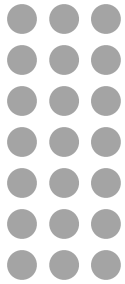

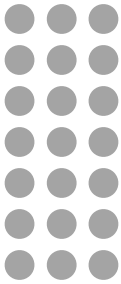

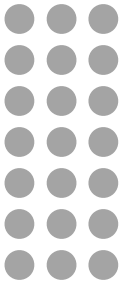

7 x 3 =

---

7 x 4 =

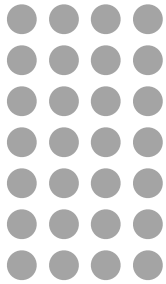

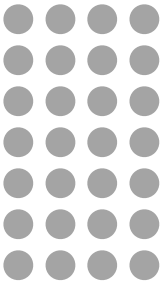

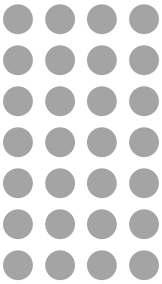

7 x 5 =

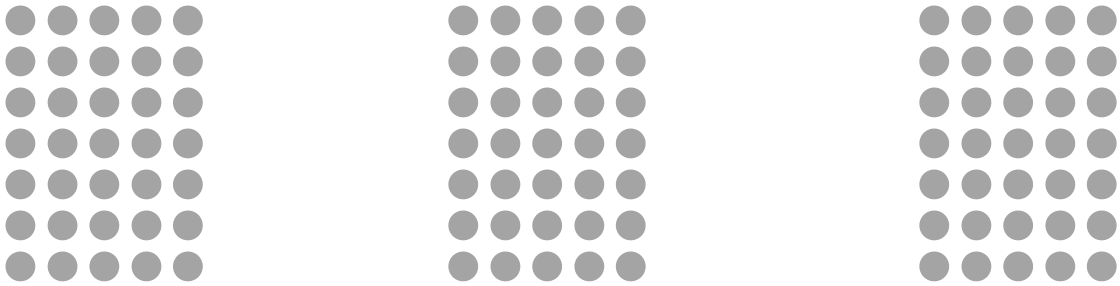

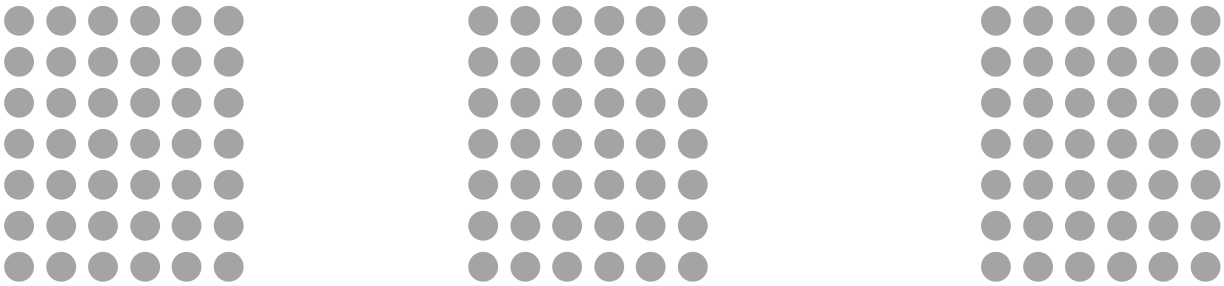

7 x 6 =

---

7 x 7 =

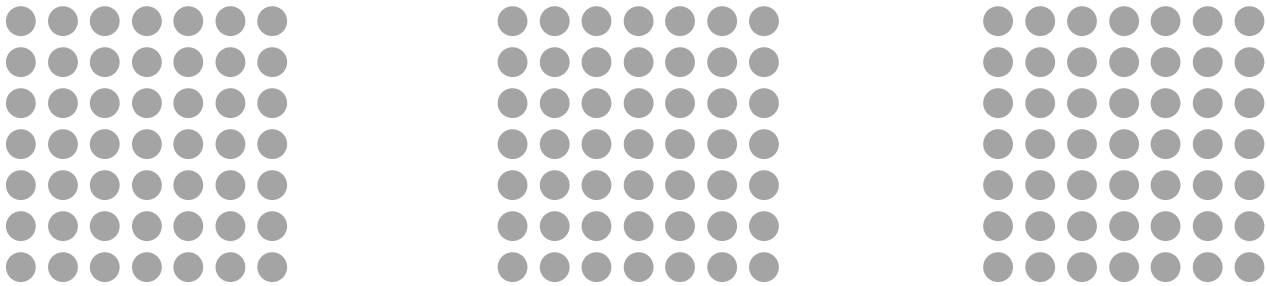

7 x 8 =

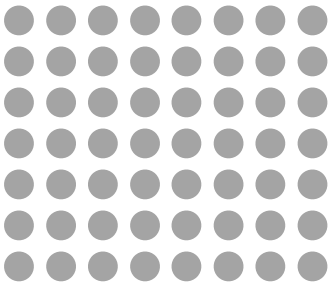

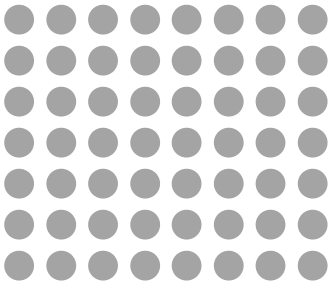

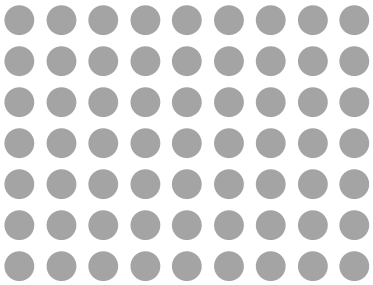

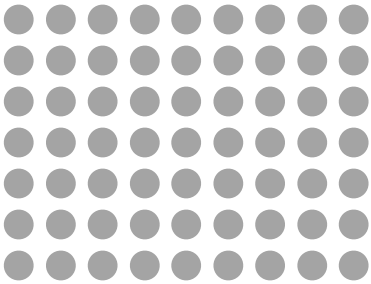

7 x 9 =

---

7 x 10 =

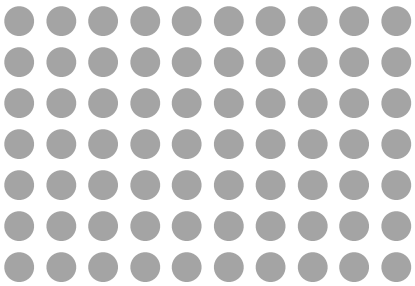

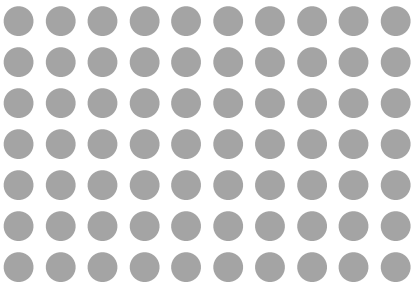

7 x 11 =

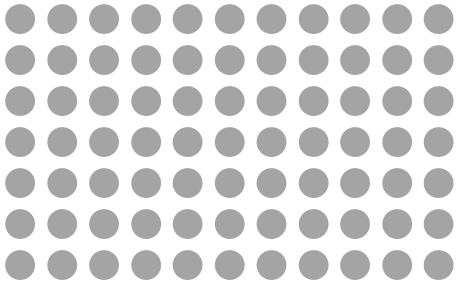

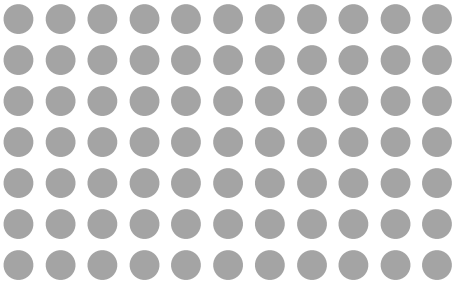

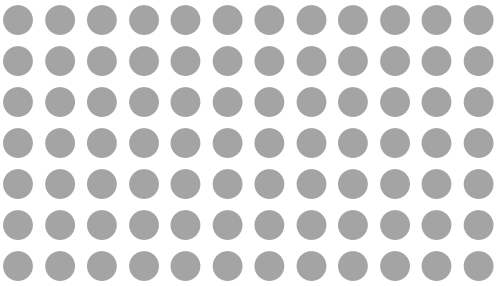

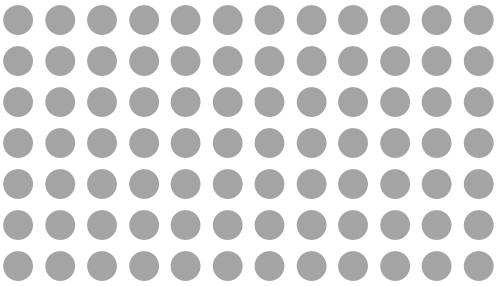

7 x 12 =

Name: _____

Show how to visualize and solve each problem in different ways.

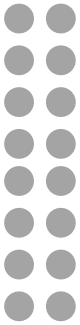

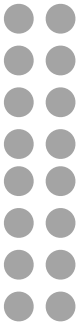

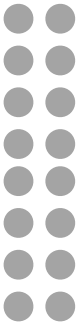

8 x 2 =

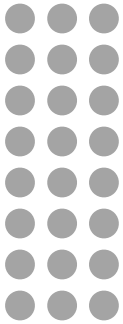

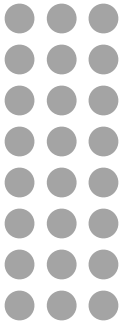

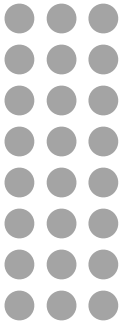

8 x 3 =

---

8 x 4 =

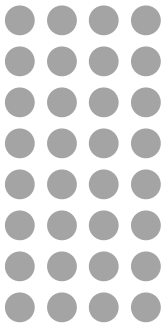

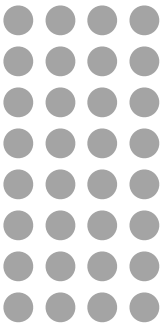

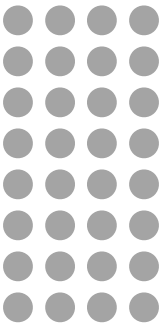

8 x 5 =

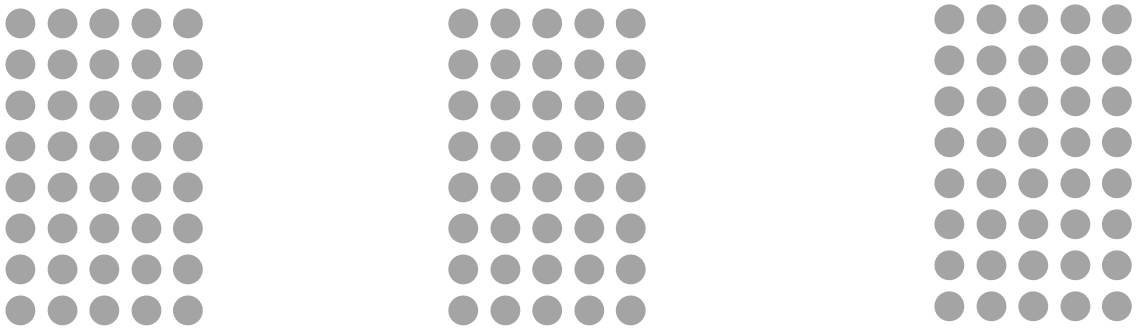

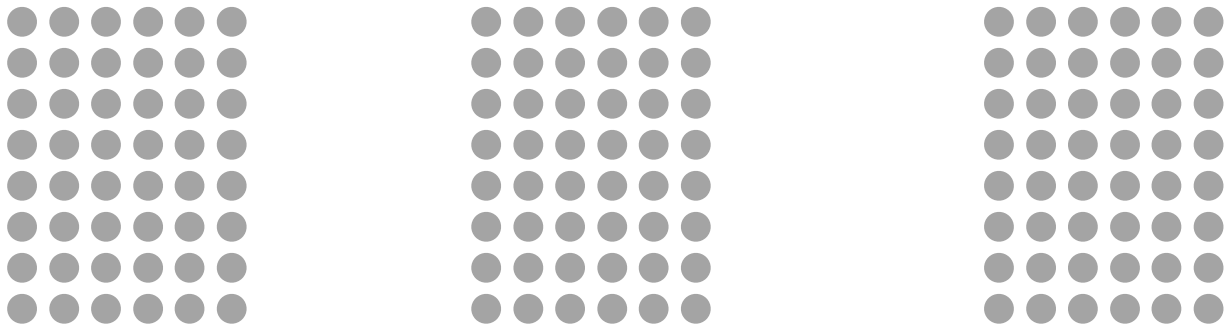

8 x 6 =

---

8 x 7 =

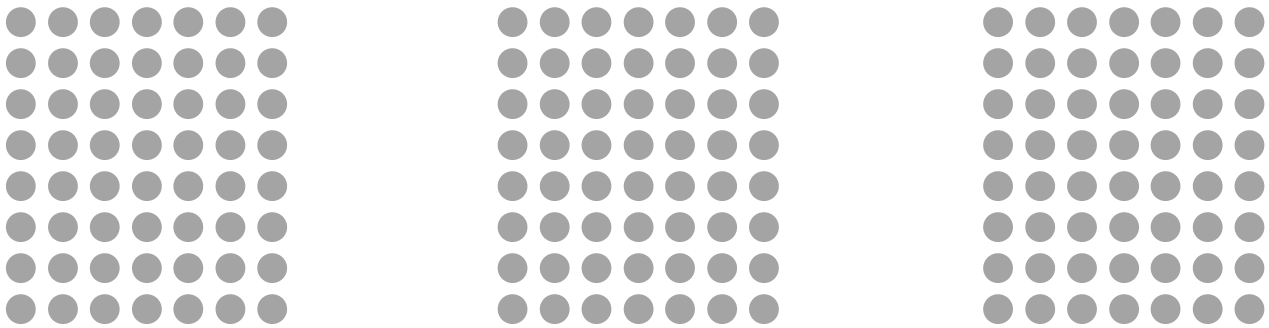

8 x 8 =

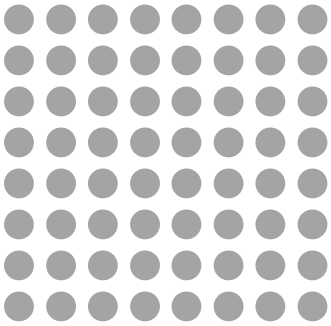

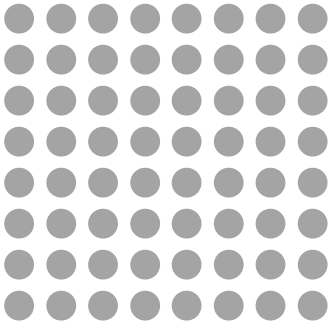

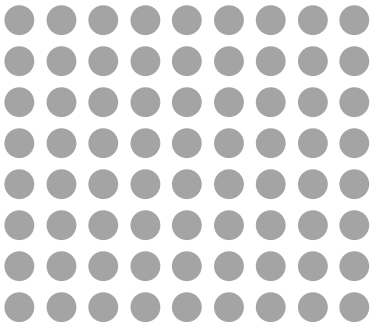

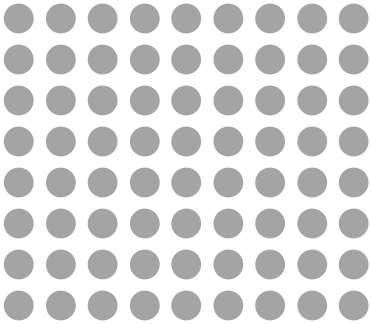

8 x 9 =

---

8 x 10 =

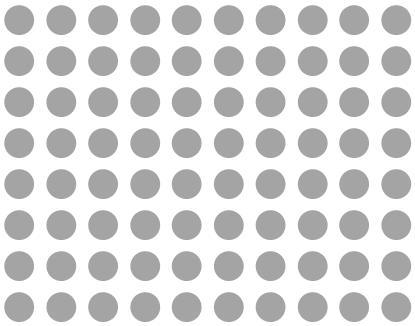

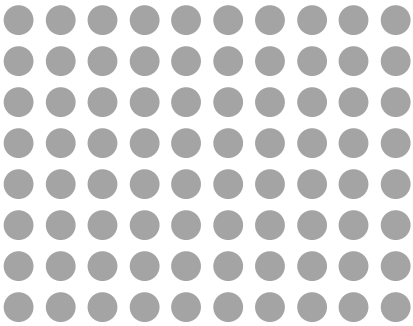

8 x 11 =

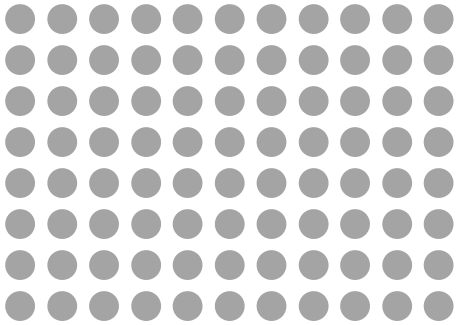

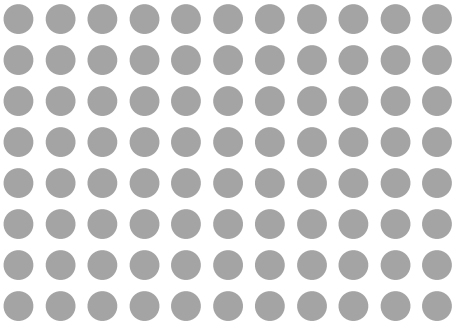

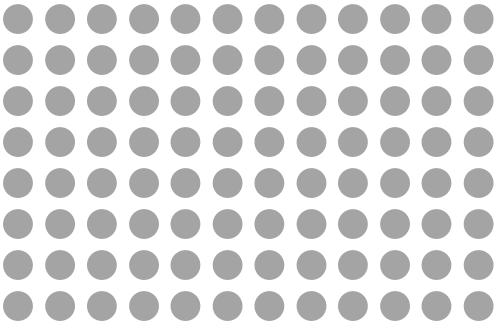

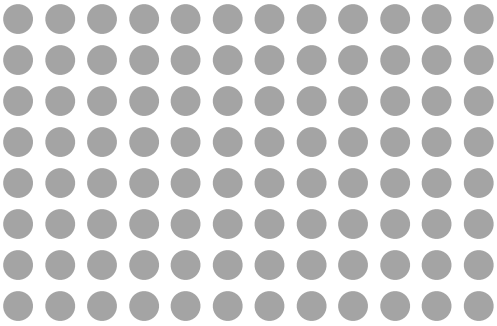

8 x 12 =

Name: _____

Show how to visualize and solve each problem in different ways.

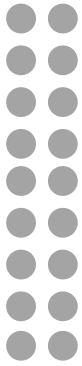

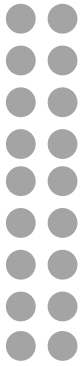

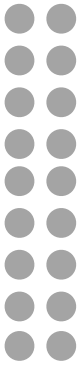

9 x 2 =

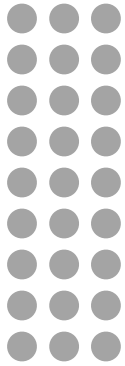

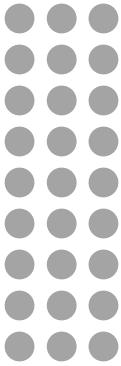

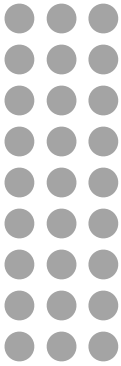

9 x 3 =

---

9 x 4 =

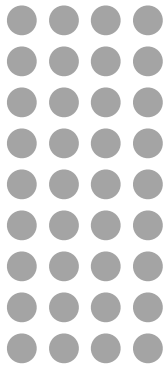

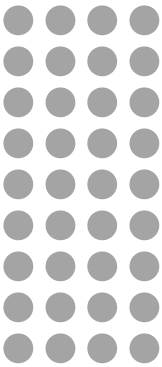

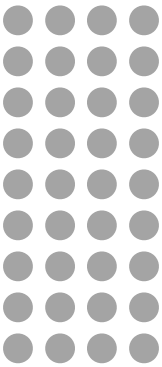

9 x 5 =

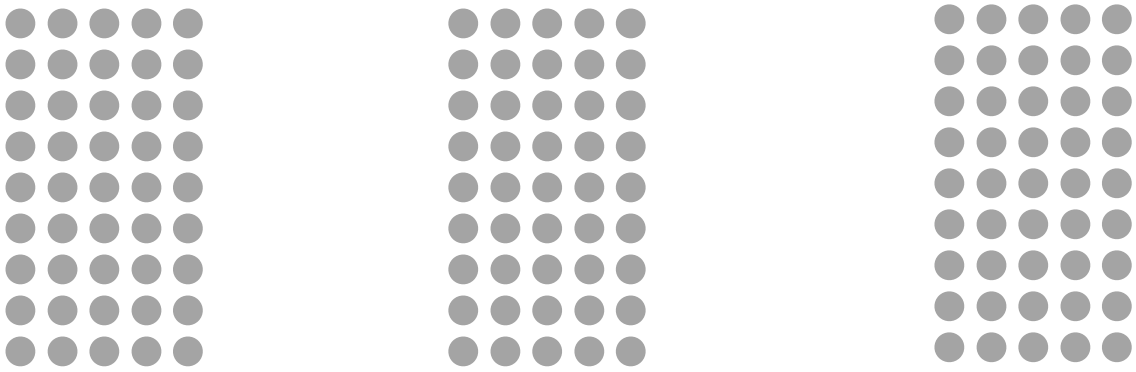

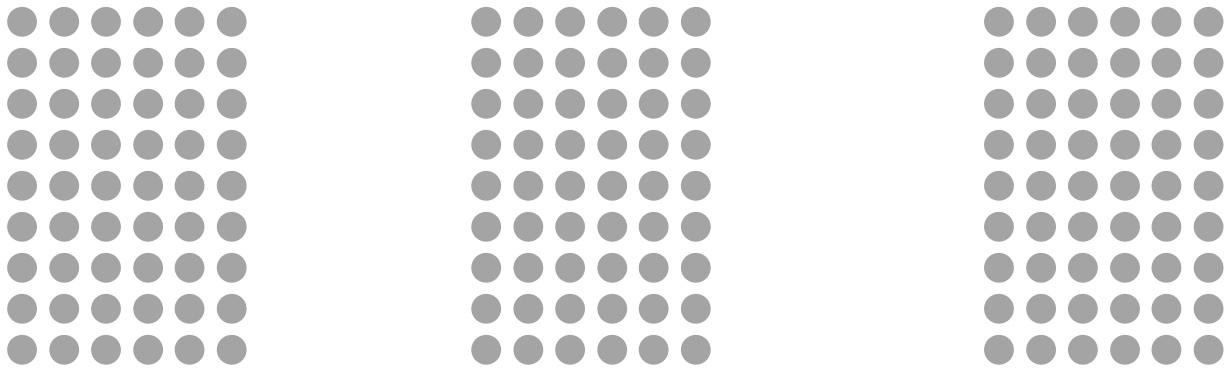

9 x 6 =

---

9 x 7 =

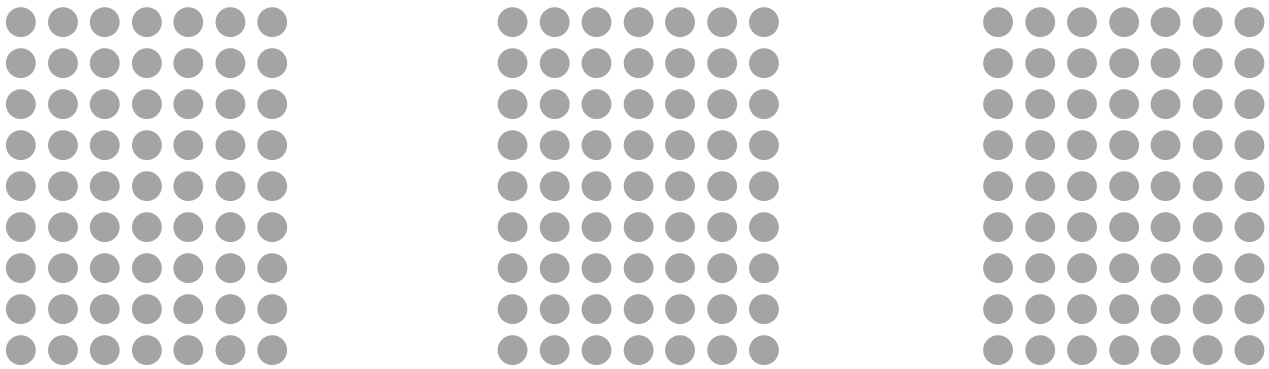

9 x 8 =

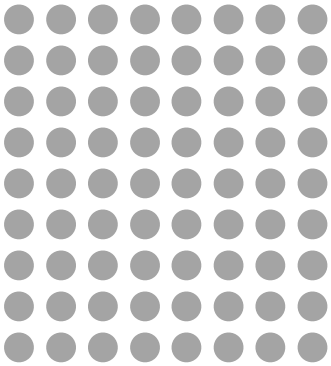

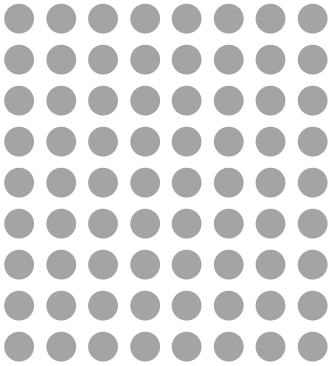

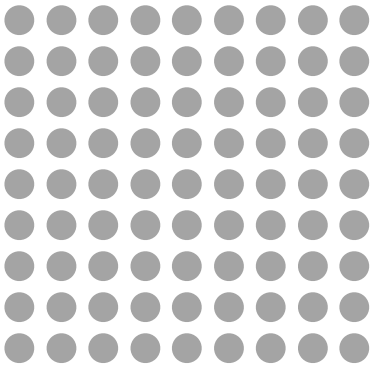

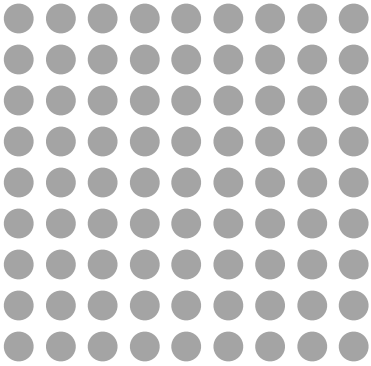

9 x 9 =

---

9 x 10 =

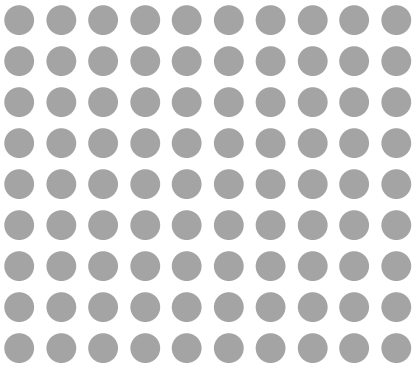

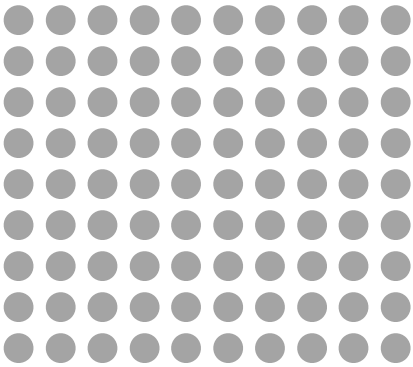

9 x 11 =

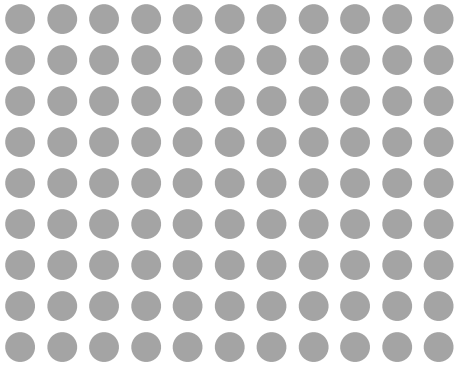

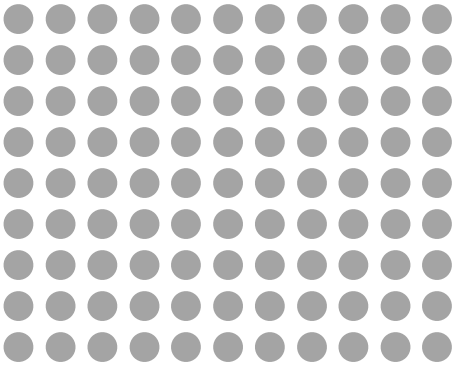

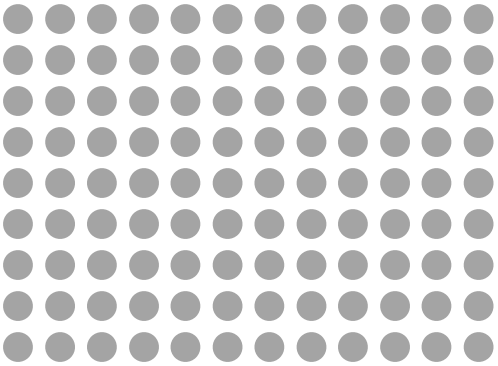

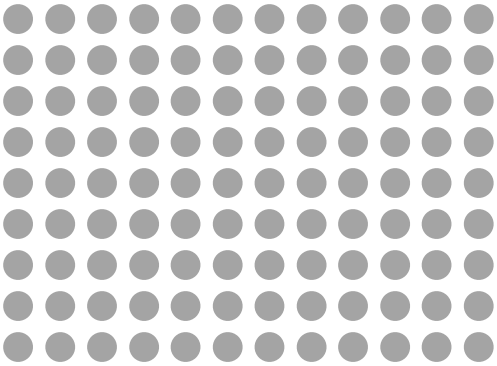

9 x 12 =

Name: _____

Show how to visualize and solve each problem in different ways.

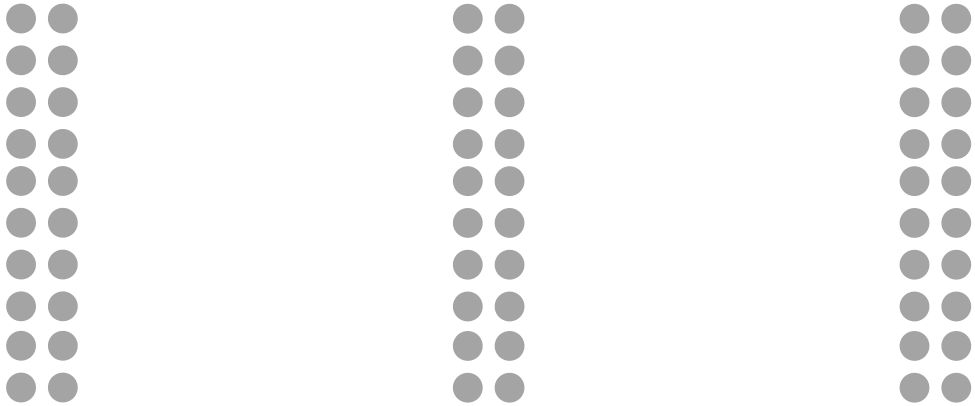

10 x 2 =

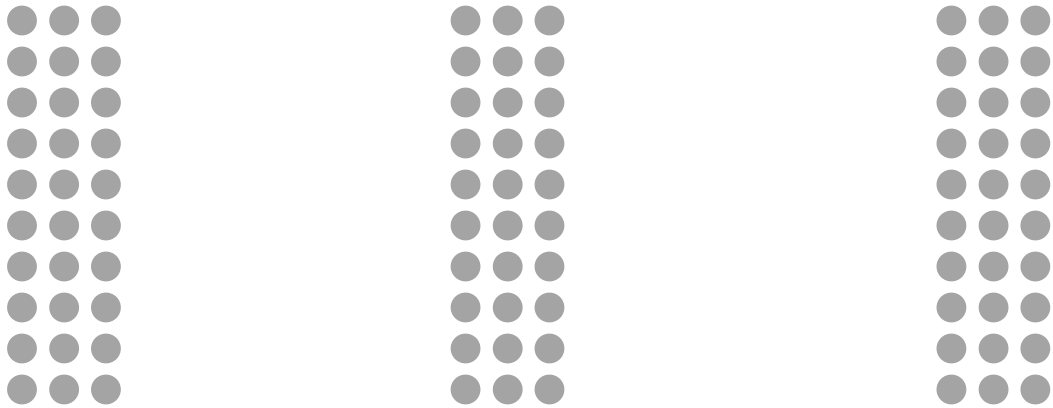

10 x 3 =

---

10 x 4 =

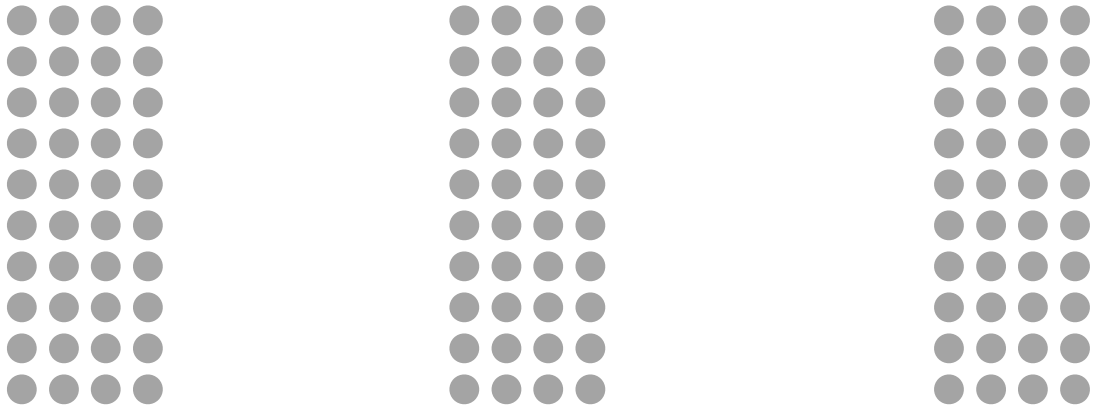

10 x 5 =

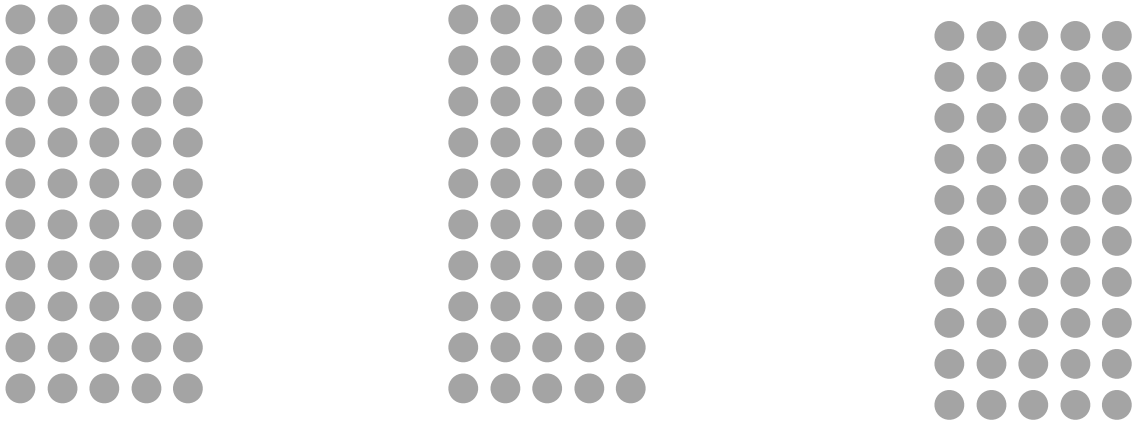

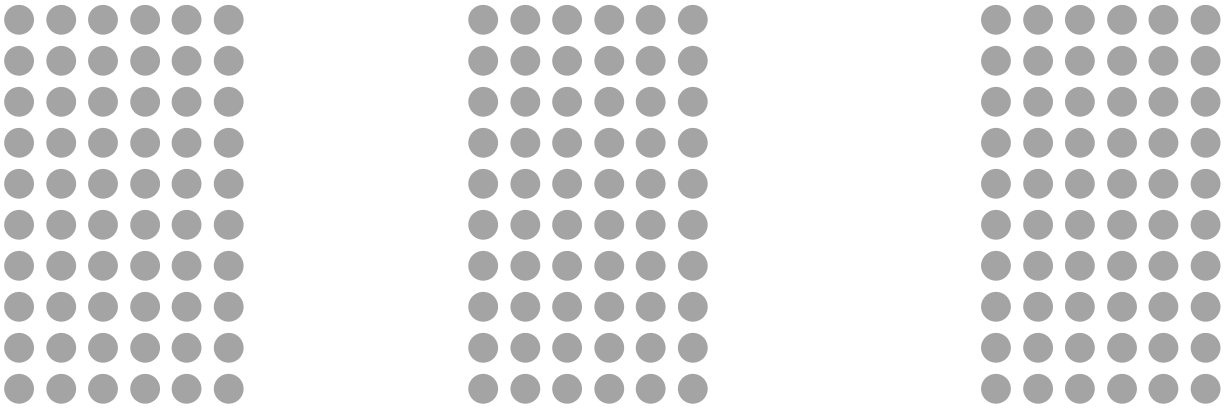

10 x 6 =

---

10 x 7 =

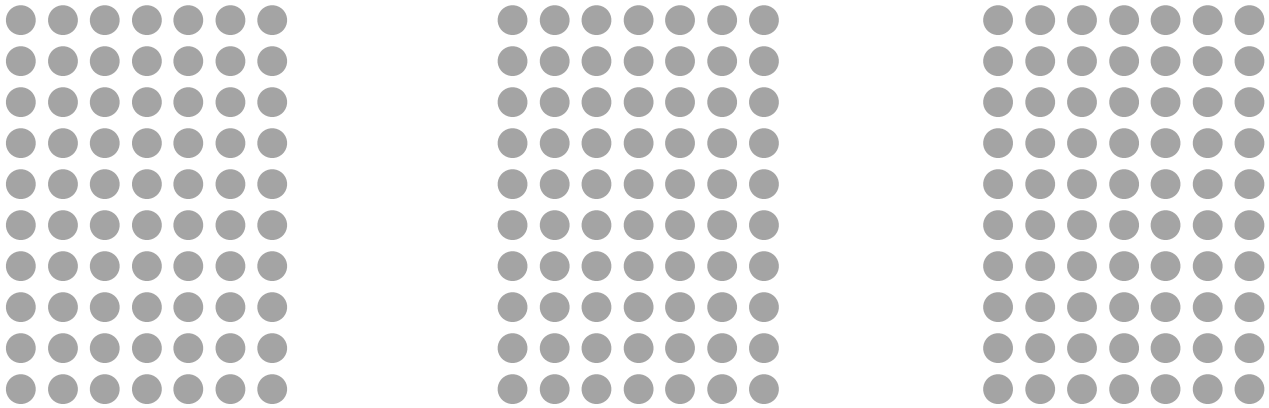

10 x 8 =

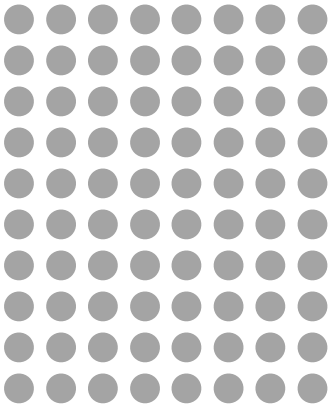

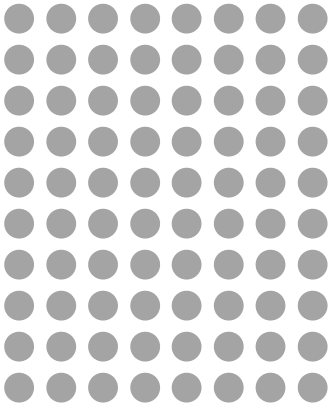

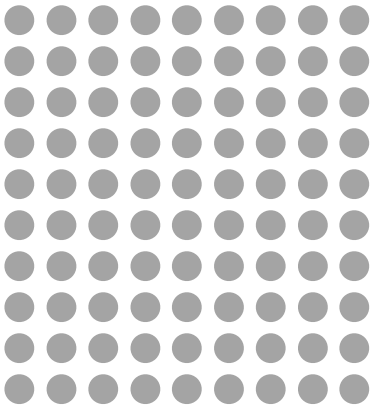

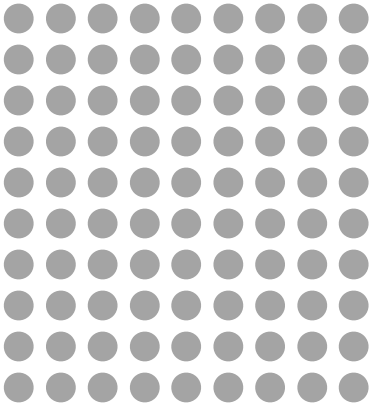

10 x 9 =

---

10 x 10 =

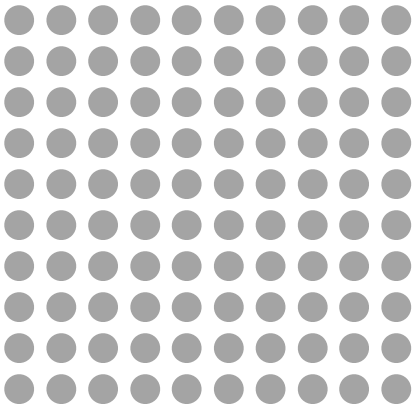

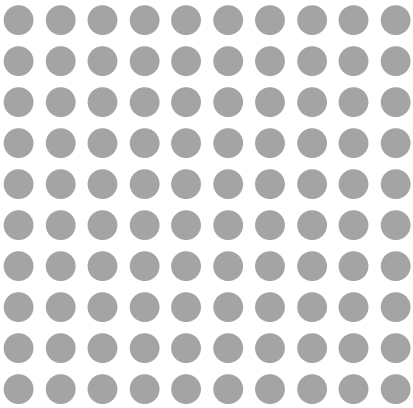

10 x 11 =

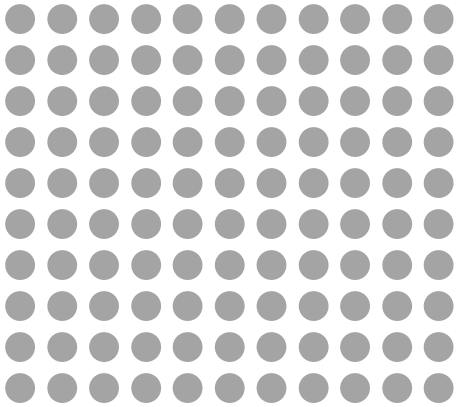

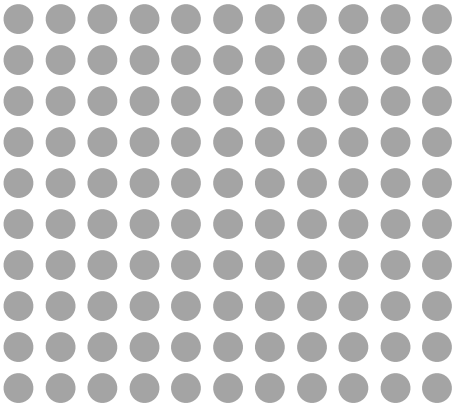

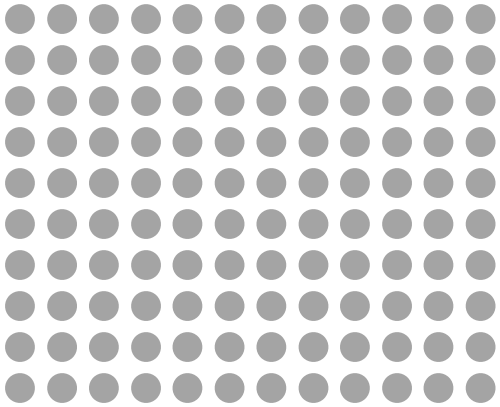

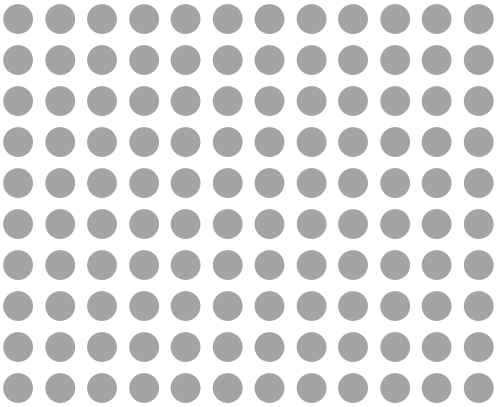

10 x 12 =